Wykonaj działania na wektorach:

1) a[3,2]; b[0,4]; a+b 2) d[0,4];e[0;-3]; e+d. 3) f[2,0]; g[1,0] ; f-g

Dodaj wektory metodą równoległoboku

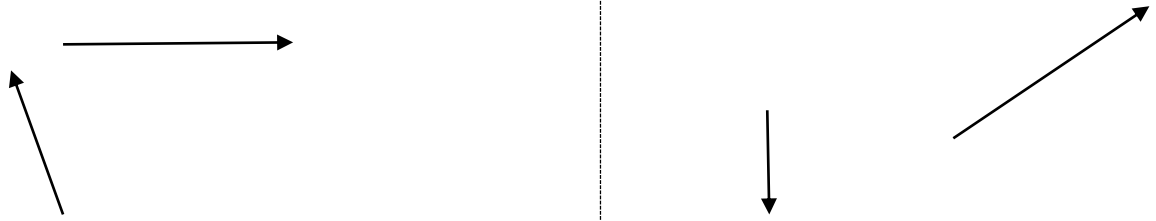

rozłoż wektor na określone kierunki

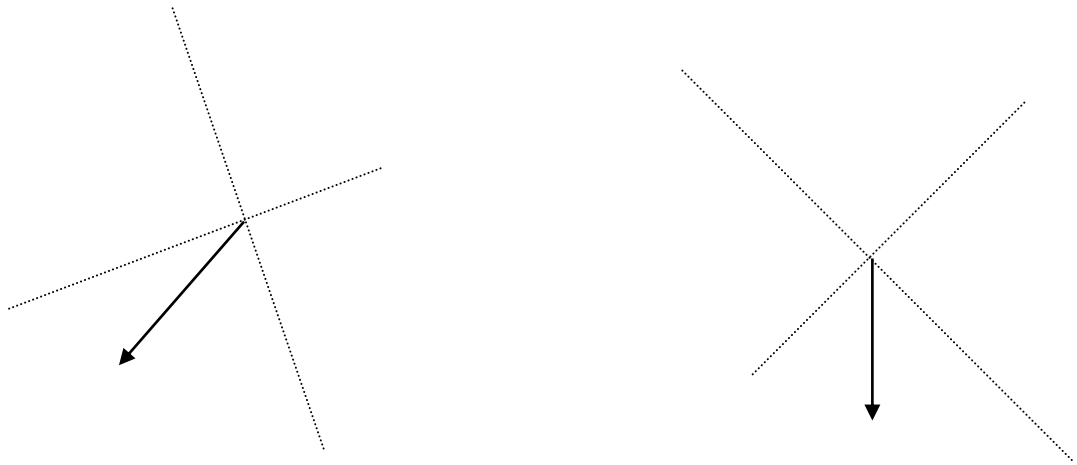